Number Explorer Missions

Give a grownup 10 high-fives, counting in fives as you go. Can you get all the way to 50?

Colour if you've done it

Try writing the Numberlings from the five times table. Can you write all of them to 50?

Colour if you've done it

Draw a star with five points. Now draw another. How many points is that altogether? Keep going until you have 10 stars. How many points is that?

Colour if you've done it

Use your Numberblock Fives to try counting backwards in fives. Start with 50, can you get all the way back to five?

Colour if you've done it

Play Together

Build it up. Find the extra sheet with the Times Tables on it.
Put Fives on each of the Five Times Tables. Now add up how many blocks each Times Table has.
Bonus. What comes next in the pattern? Use your Fives to work it out!

For your next mission, find the episode 'One Giant Step Squad'

Print pages 1 and 2 double-sided and fold in half to make a booklet

Sky High Fives

This mission belongs to

_____

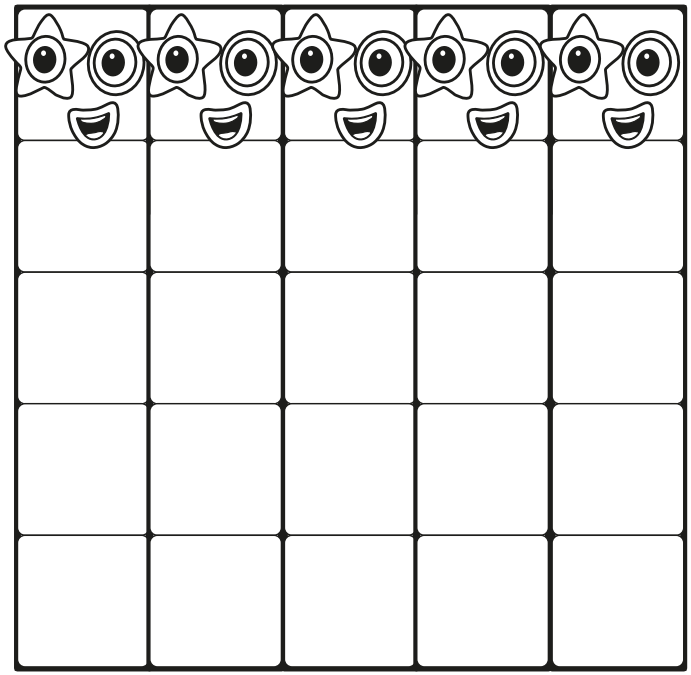

Which square Numberblock is the same as Five Fives? Count the blocks if you need help!

5 5 5 5 5

Numbers to 100 | Five Times Table | Sky High Fives

©Alphablocks Ltd 2023

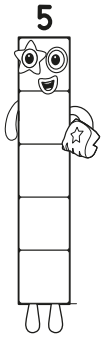

Cut out your Numberblock Fives and use them to help you answer the questions.

How Many Fives?

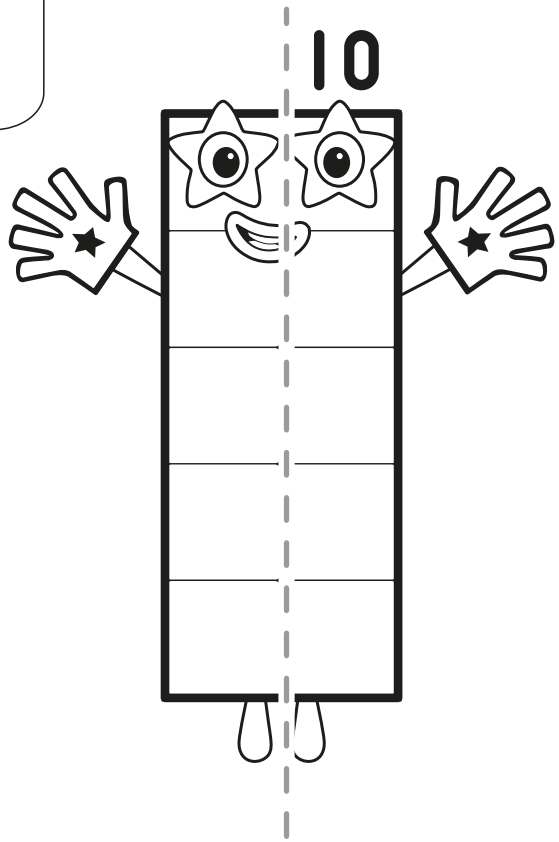

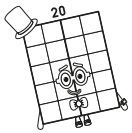

How many Fives make Ten?
Use your Fives to find out!

Now, see if you can use the Fives to create Numberblock 50.

Colour if you've done it

Find it

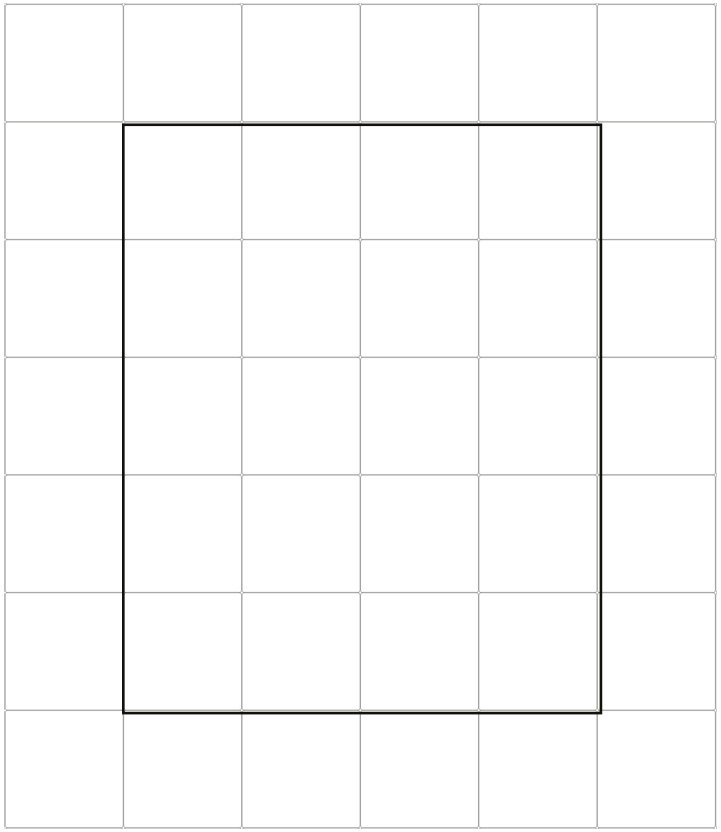

Which Numberblock is the same as four Fives?
Use your Fives to work it out!

Can you find the right Numberblock hiding on the page?

Colour if you've done it

©Alphablocks Ltd 2023

Build it Up

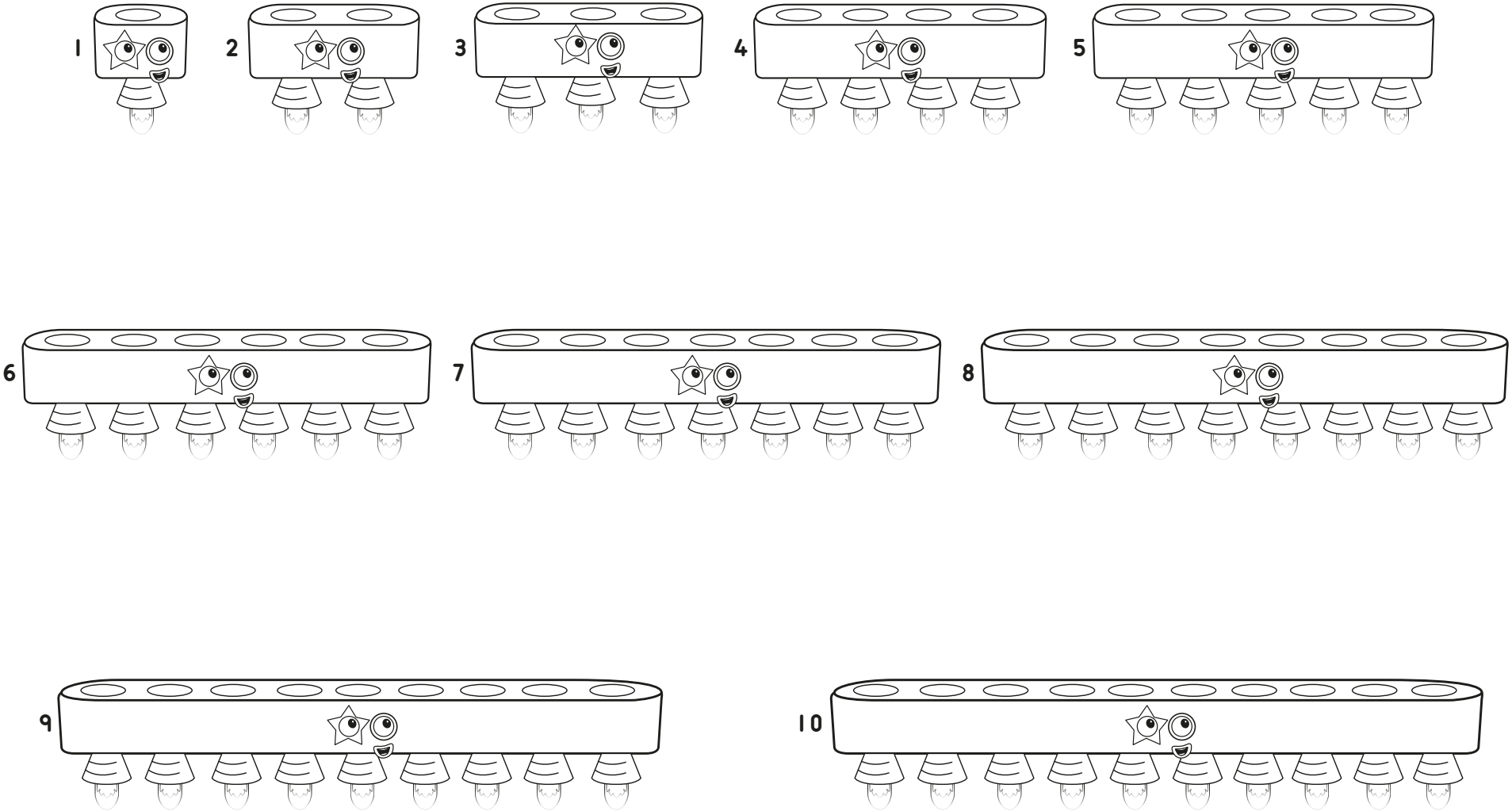

Put Fives on each of the Five Times Tables. Now use your Fives to say how many on each Times Table.

High Fives

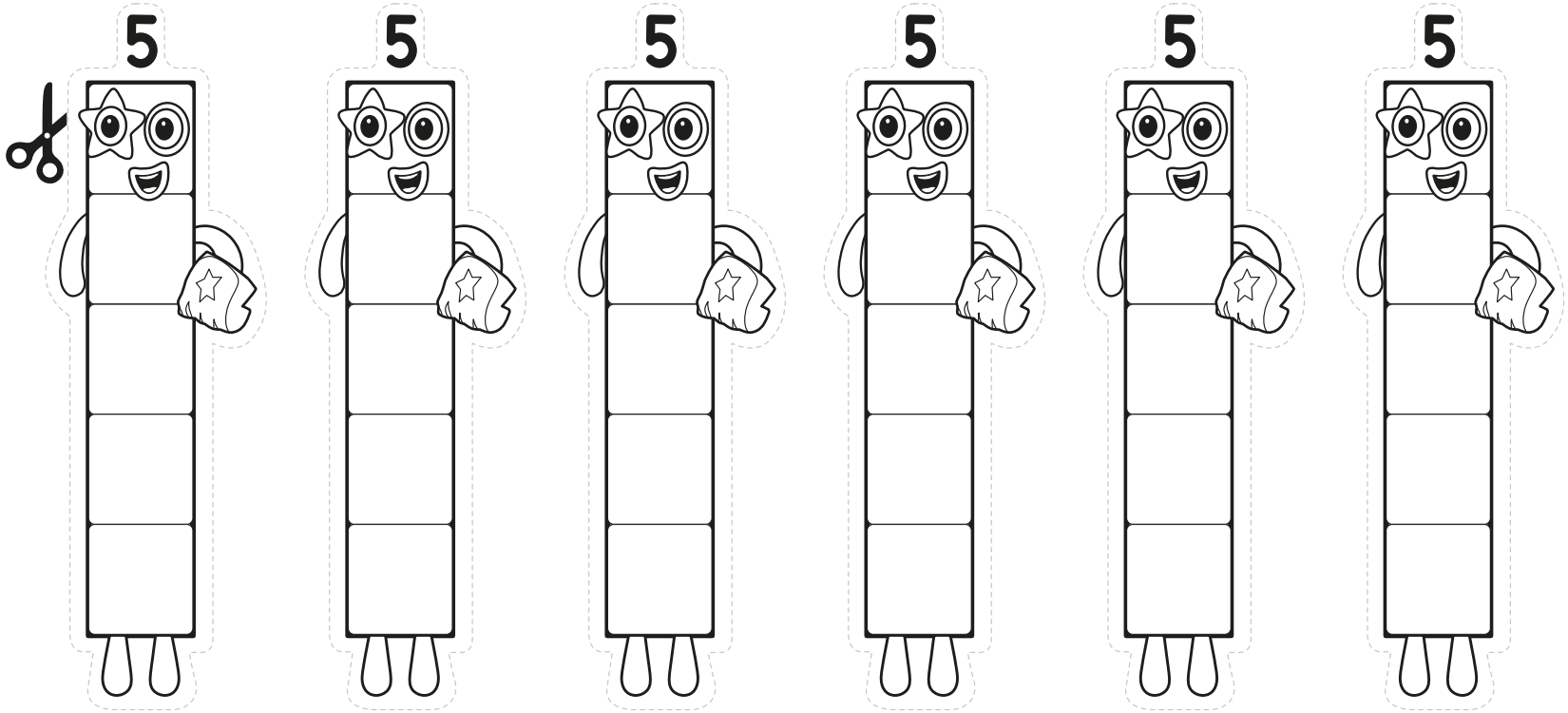

Play Together

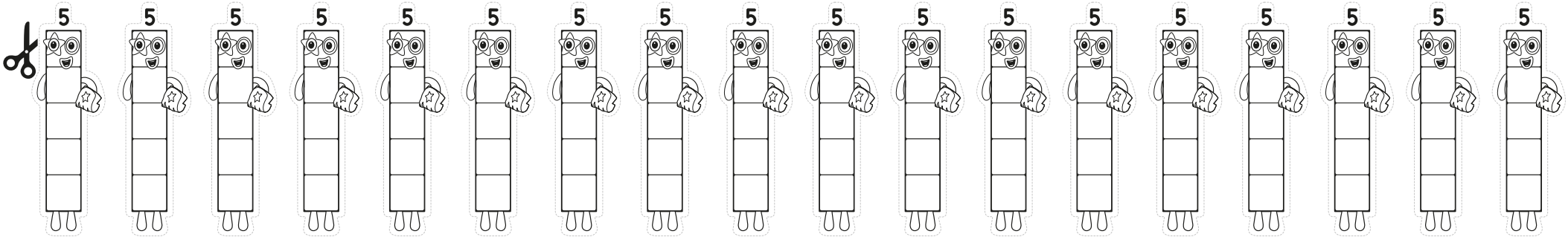

Put Fives on each of the Five Times Tables.

©Alphablocks Ltd 2023